CENTRO EDUCACIONAL ANDRÉ LUIZ

Nome: _____ Data: 27/04/2020

Professora: Hevelin Turma: Pré-Escolar II

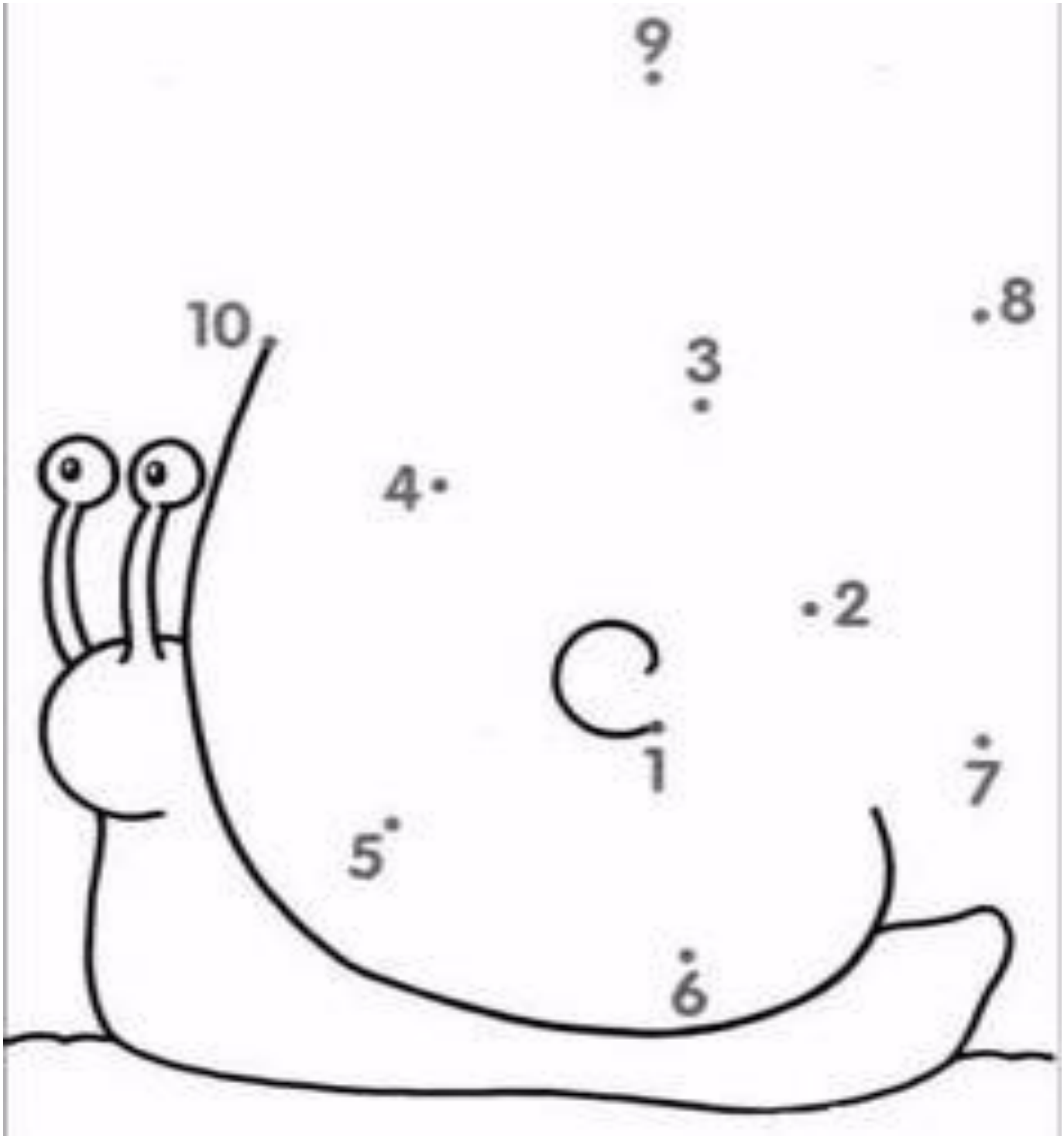

Ligue na sequencia.

CENTRO EDUCACIONAL ANDRÉ LUIZ

Nome: _____ Data: 27/04/2020

Professora: Hevelin Turma: Pré-Escolar II

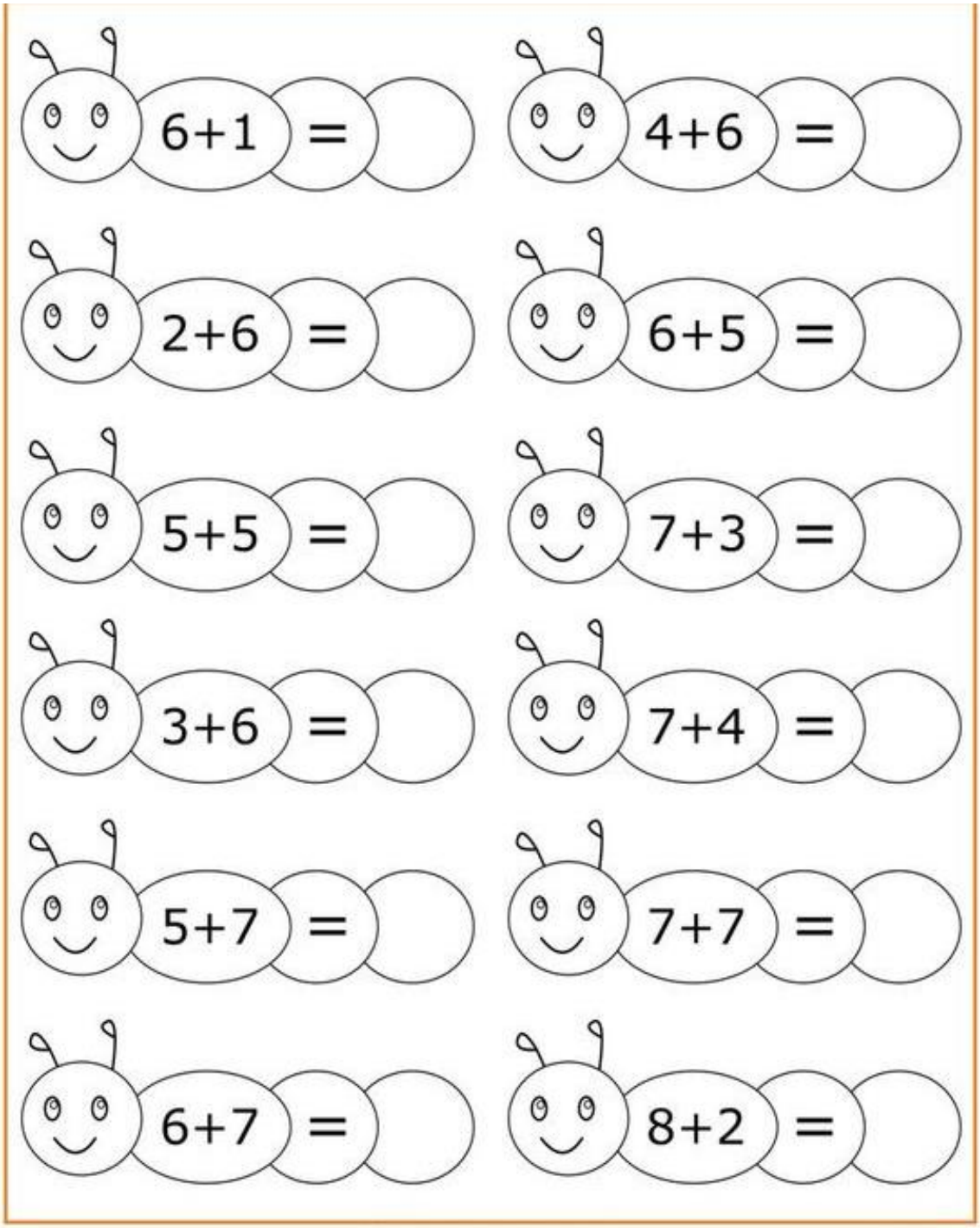

Vamos somar?

CENTRO EDUCACIONAL ANDRÉ LUIZ

Nome: _____ Data: 27/04/2020

Professora: Hevelin Turma: Pré-Escolar II

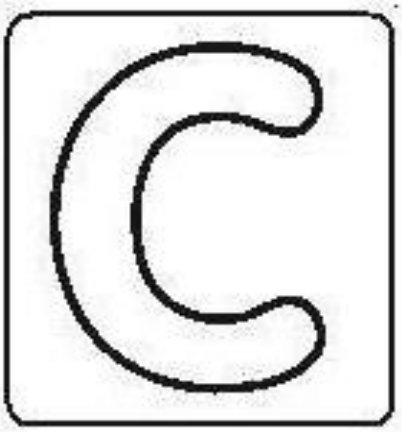

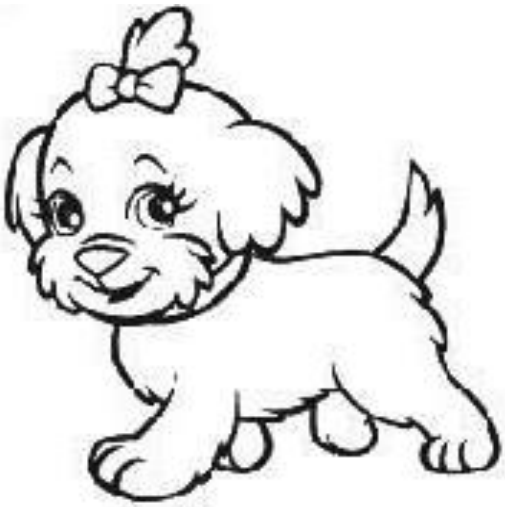

COMPLETE E COPIE AS PALAVRAS: CA

O..... BO..... TOU..... FO.....

TO..... PIPO..... VA..... DI.....

JA..... MA..... NU..... TA.....

RI..... BI..... FI..... ROU.....

CENTRO EDUCACIONAL ANDRÉ LUIZ

Nome: _____ Data: 27/04/2020

Professora: Hevelin Turma: Pré-Escolar II

①

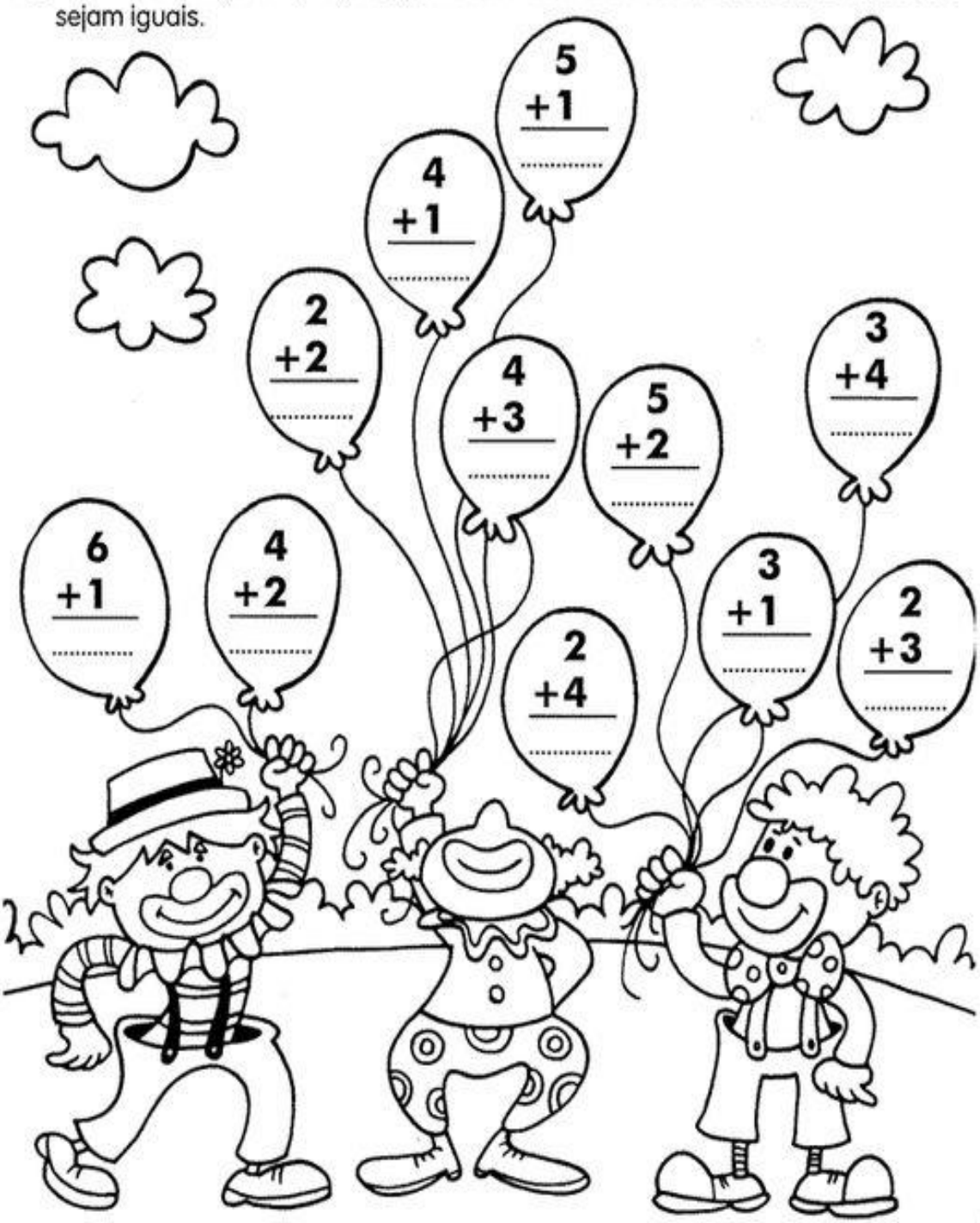

Resolva as adições e, depois, pinte da mesma cor os balões cujos resultados sejam iguais.

CENTRO EDUCACIONAL ANDRÉ LUIZ

Nome: _____Data: 28/04/2020

Professora: Hevelin Turma: Pré-Escolar II

Copiar a família da consoante b, b, B e B

b b

B B

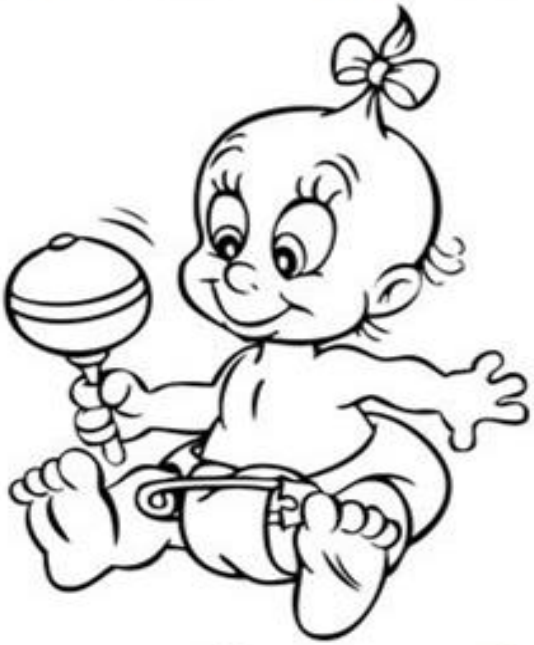

ba be bi bo bu

_____ _____ _____ _____ _____

_____ _____ _____ _____ _____

Ba Be Bi Bo Bu

_____ _____ _____ _____ _____

_____ _____ _____ _____ _____

CENTRO EDUCACIONAL ANDRÉ LUIZ

Nome: _____ Data: 28/04/2020

Professora: Hevelin Turma: Pré-Escolar II

CUBRA AS LETRAS E LEIA.

C a ⇨ _____
C o ⇨ _____
C u ⇨ _____

C a ⇨ _____
C o ⇨ _____
C u ⇨ _____

COPIE AS FAMÍLIAS SILÁBICAS:

ca – co – cu

Ca – Co – Cu

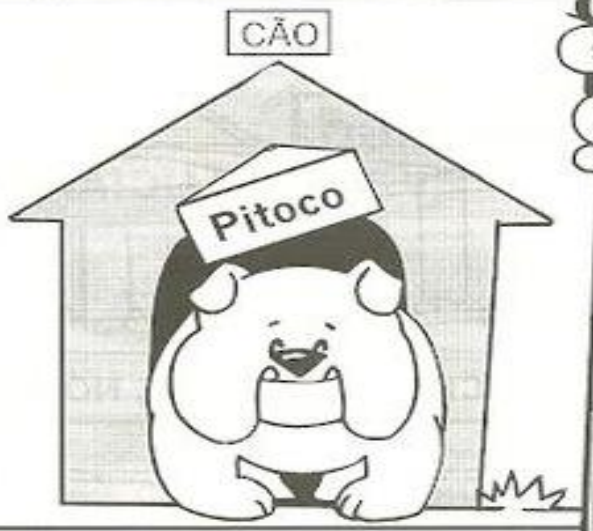

COMPLETE AS PALAVRAS COM AS SÍLABAS FALTOSAS.

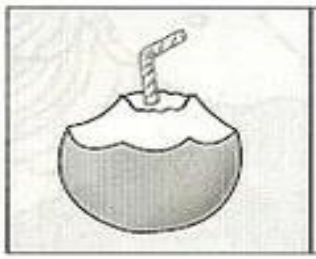

coco
___co
co___

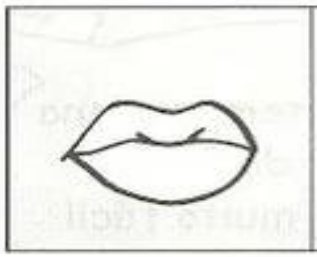

boca
bo___
___ca

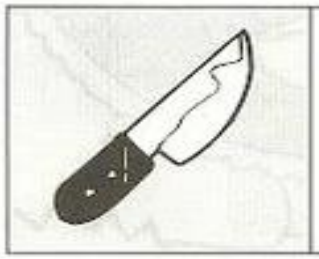

faca
fa___
___ca

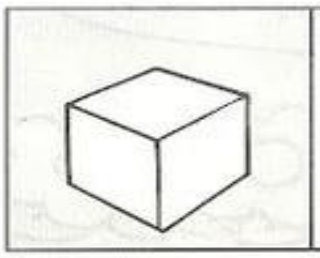

cubo
___bo
cu___

CENTRO EDUCACIONAL ANDRÉ LUIZ

Nome: _____ Data: 28/04/2020

Professora: Hevelin Turma: Pré-Escolar II

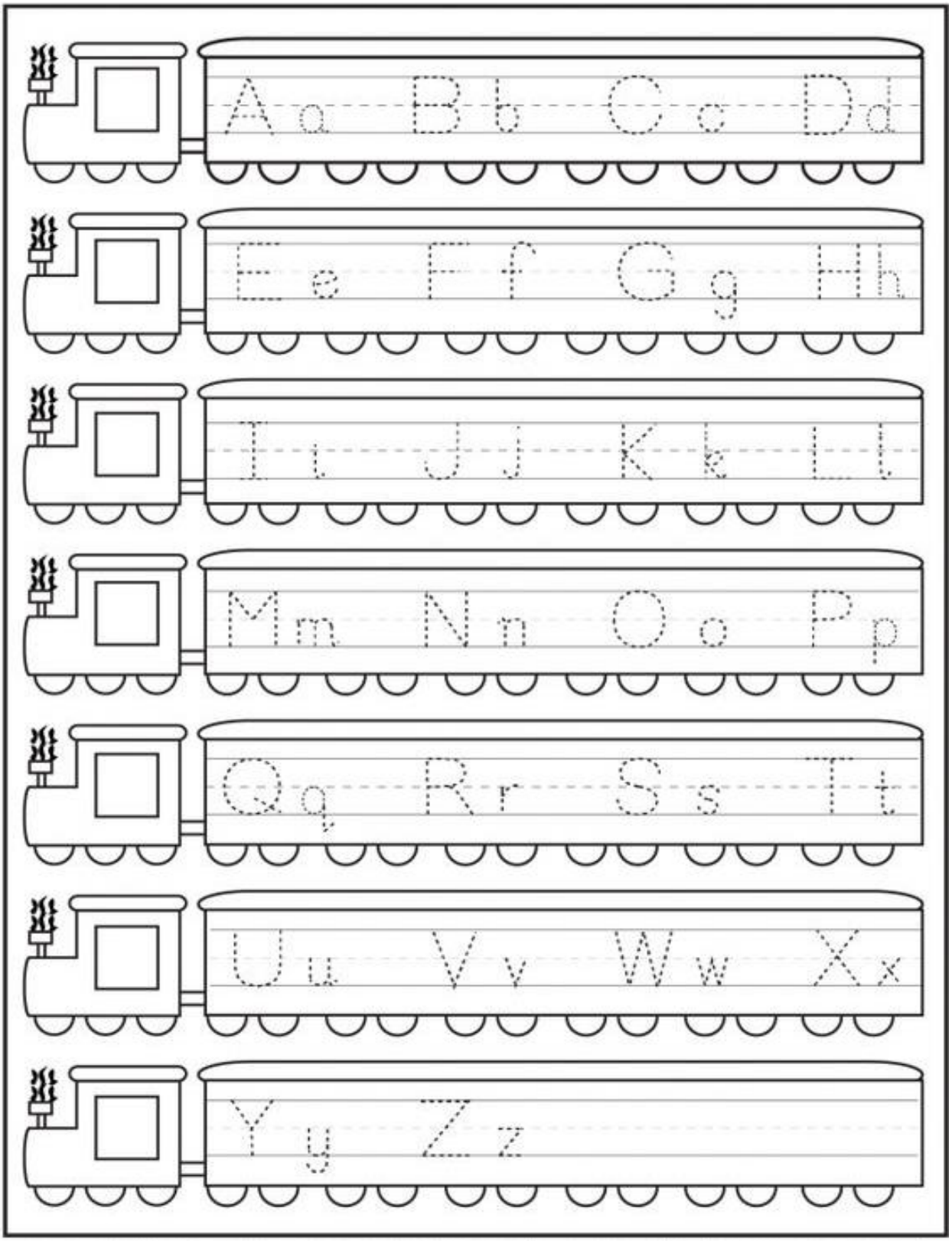

CENTRO EDUCACIONAL ANDRÉ LUIZ

Nome: _____ Data: 28/04/2020

Professora: Hevelin Turma: Pré-Escolar II

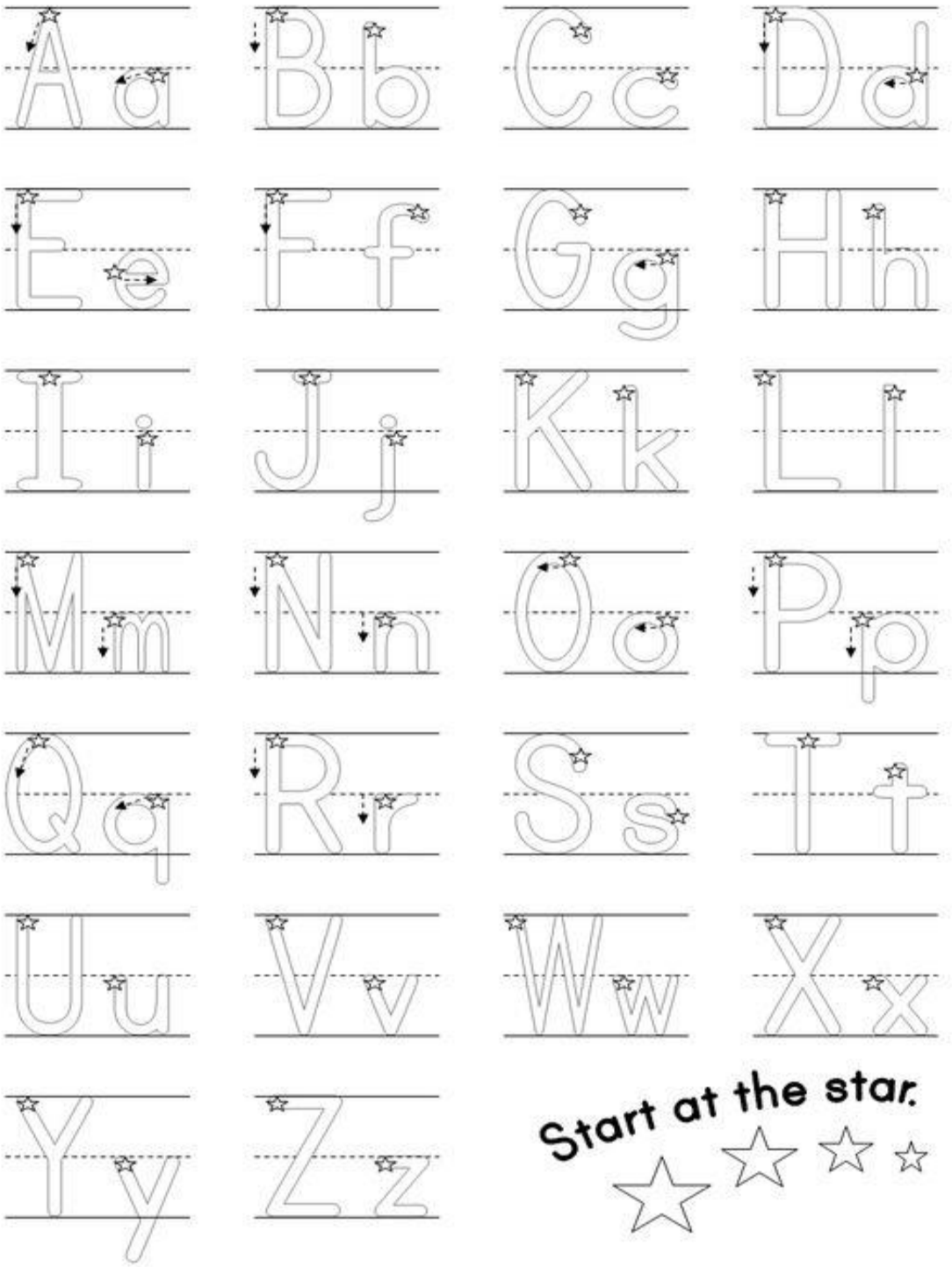

Copyright 2010: KidsTV123.com

CENTRO EDUCACIONAL ANDRÉ LUIZ

Nome: _____ Data: 29/04/2020

Professora: Hevelin Turma: Pré-Escolar II

1) OBSERVE OS DESENHOS E CIRCULE O NUMERAL QUE REPRESENTA A QUANTIDADE DE ELEMENTOS EM CADA CONJUNTO.

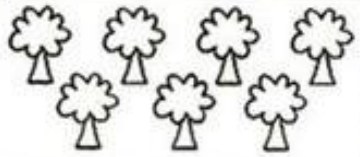	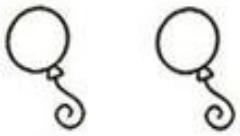	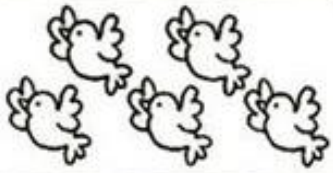
6 7 8	0 1 2	5 6 7
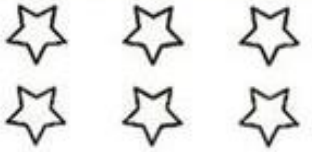	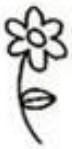	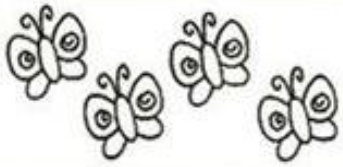
4 5 6	1 2 3	3 4 5
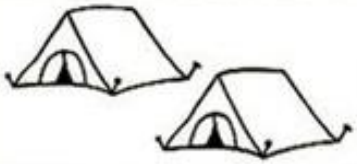	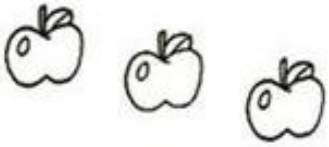	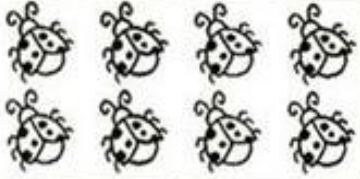
1 2 3	3 4 5	6 7 8
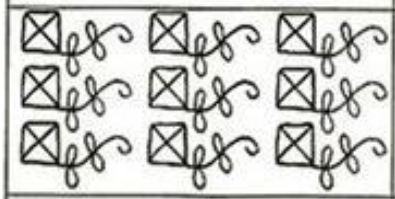	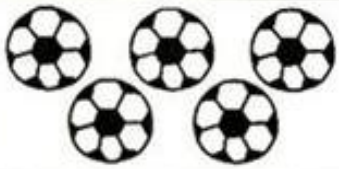	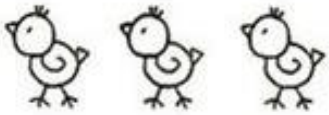
7 8 9	4 5 6	3 4 5

2) PINTE DE LARANJA OS CONJUNTOS QUE REPRESENTAM CINCO ELEMENTOS.

CENTRO EDUCACIONAL ANDRÉ LUIZ

Nome: _____ Data: 29/04/2020

Professora: Hevelin Turma: Pré-Escolar II

7-

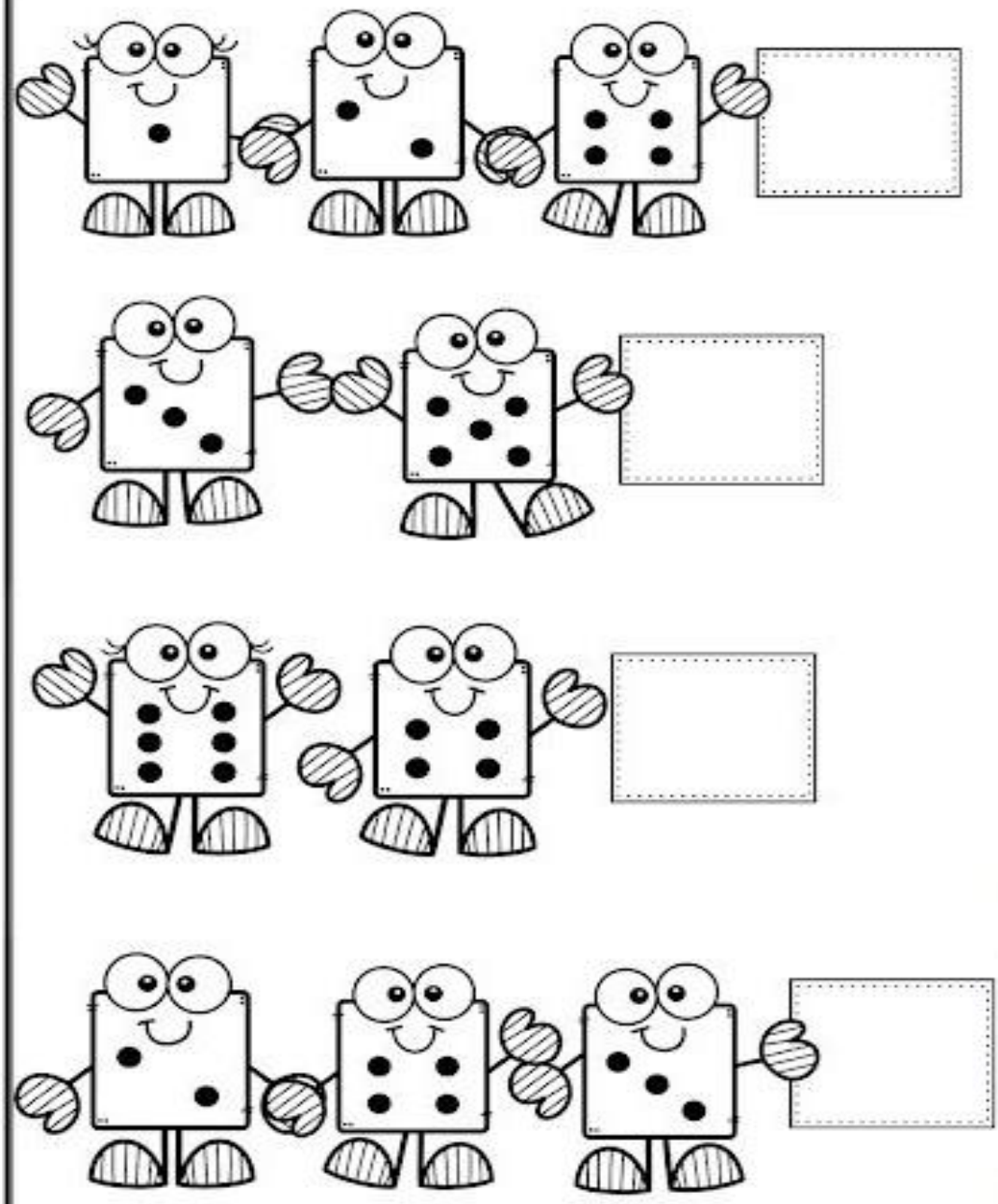

CONTE, JUNTE OS PONTINHOS E REGISTRE.

CENTRO EDUCACIONAL ANDRÉ LUIZ

Nome: _____ Data: 29/04/2020

Professora: Hevelin Turma: Pré-Escolar II

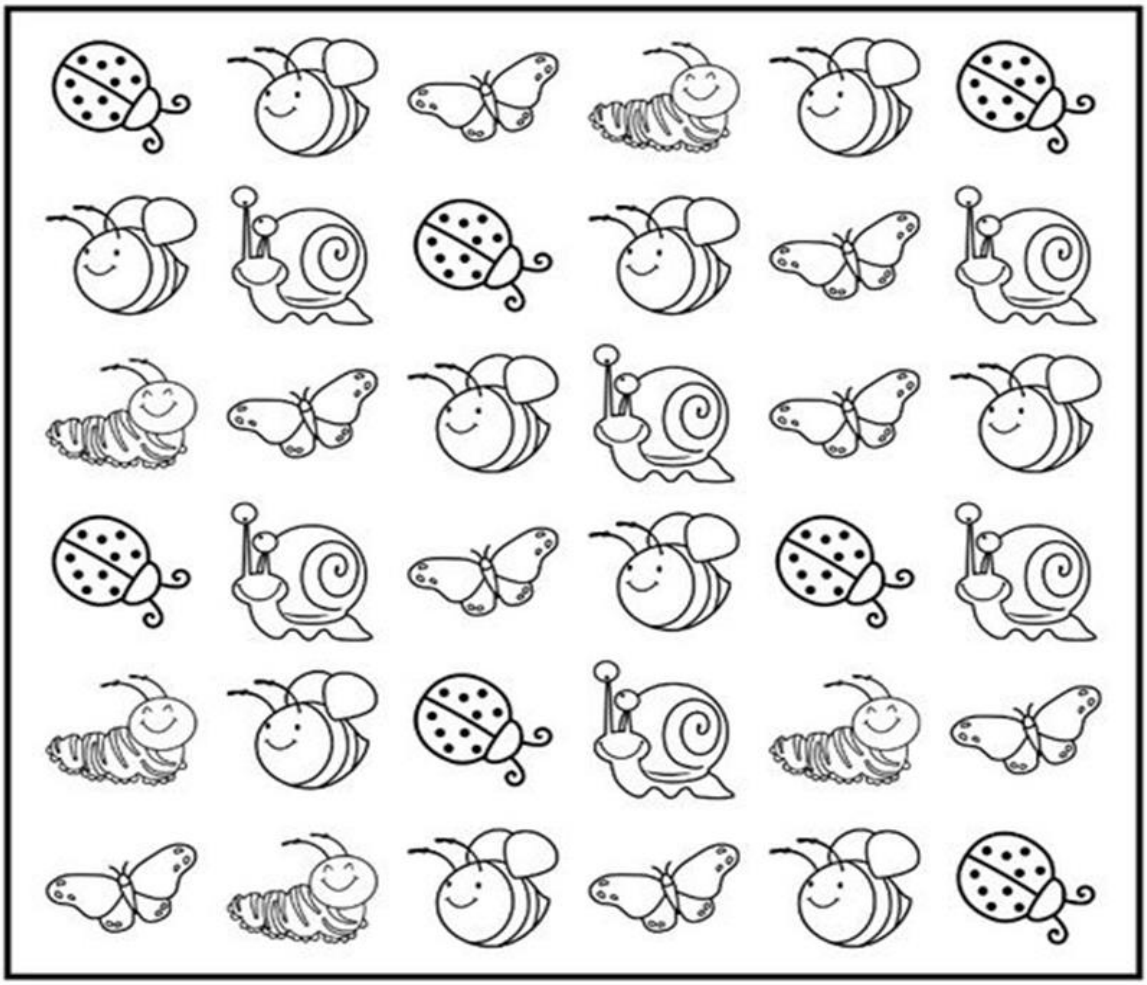

A	1	2	3	4	5	6	7	8	9	10

CENTRO EDUCACIONAL ANDRÉ LUIZ

Nome: _____ Data: 29/04/2020

Professora: Hevelin Turma: Pré-Escolar II

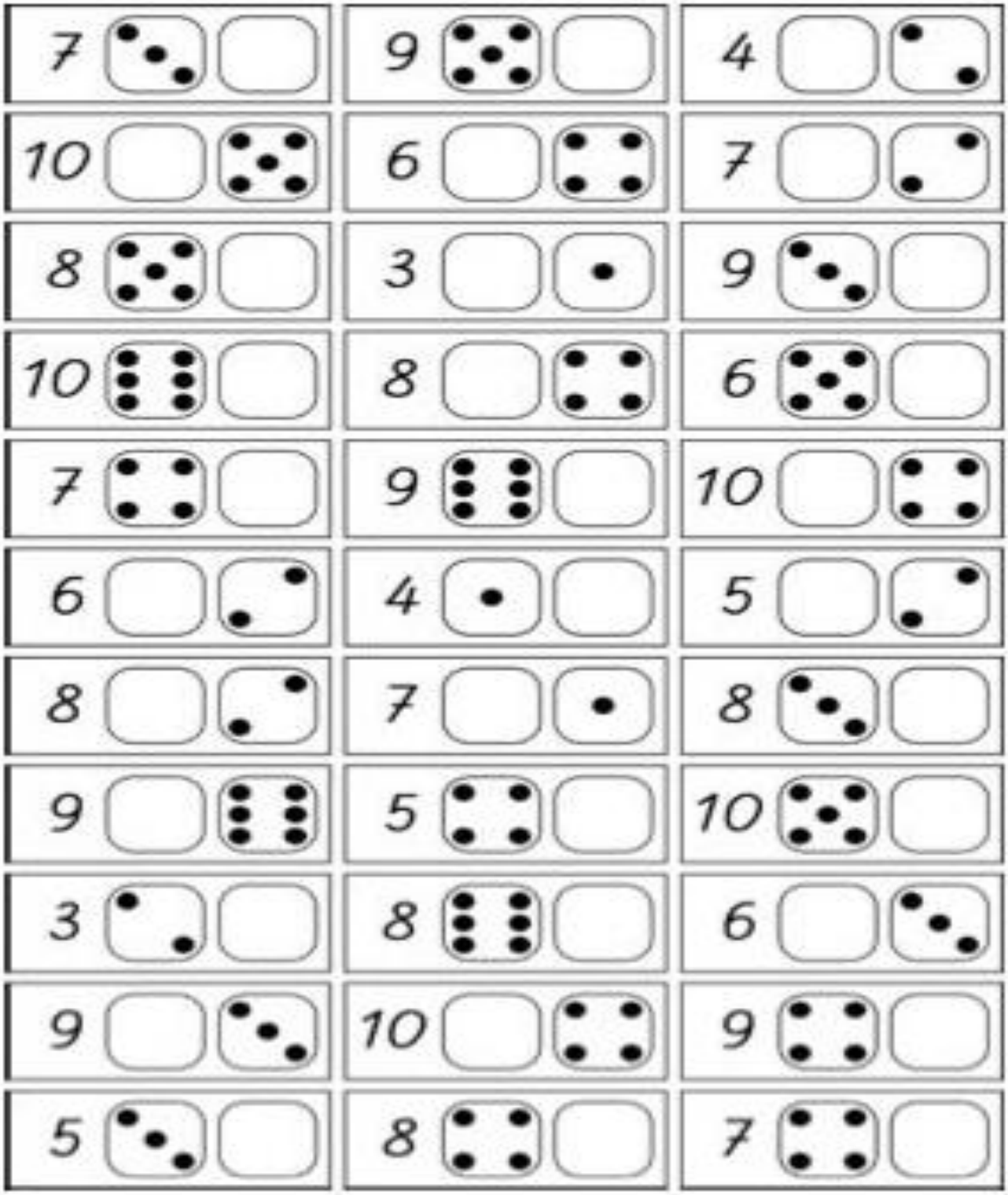

CENTRO EDUCACIONAL ANDRÉ LUIZ

Nome: _____ Data:30/04/2020

Professora: Hevelin Turma: Pré-Escolar II

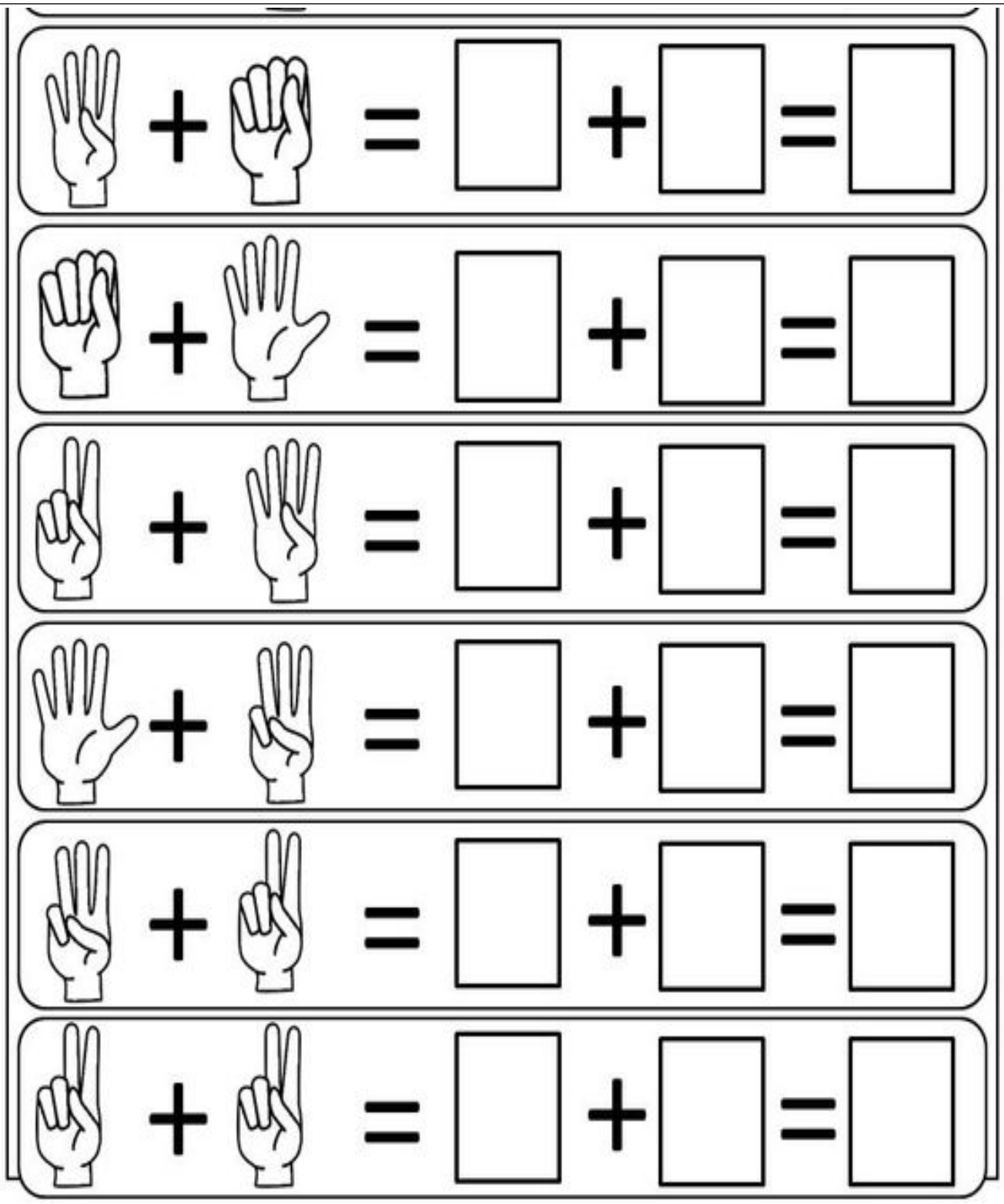

CENTRO EDUCACIONAL ANDRÉ LUIZ

Nome: _____ Data: 30/04/2020

Professora: Hevelin Turma: Pré-Escolar II

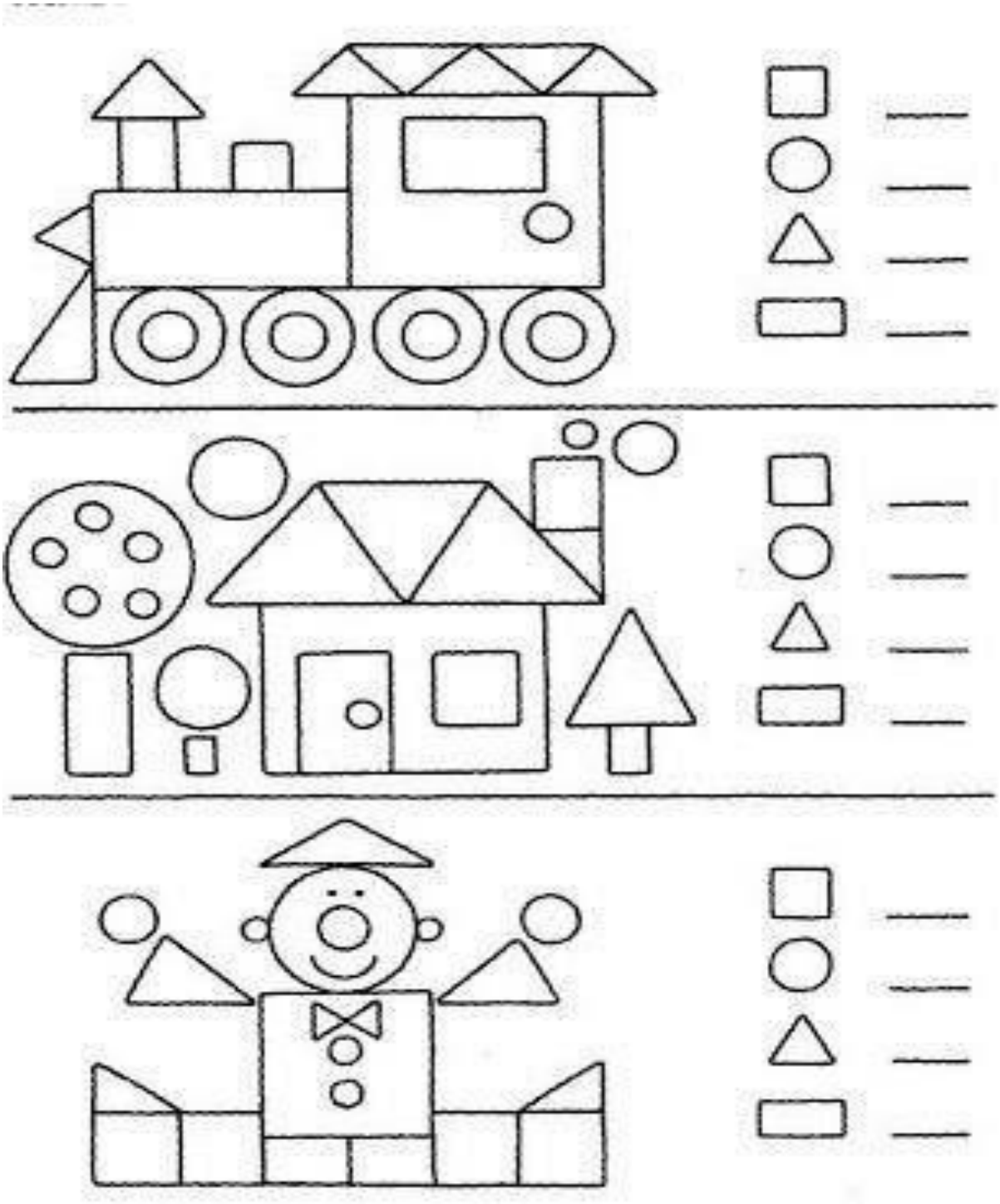

CENTRO EDUCACIONAL ANDRÉ LUIZ

Nome: _____ Data: 30/04/2020

Professora: Hevelin Turma: Pré-Escolar II

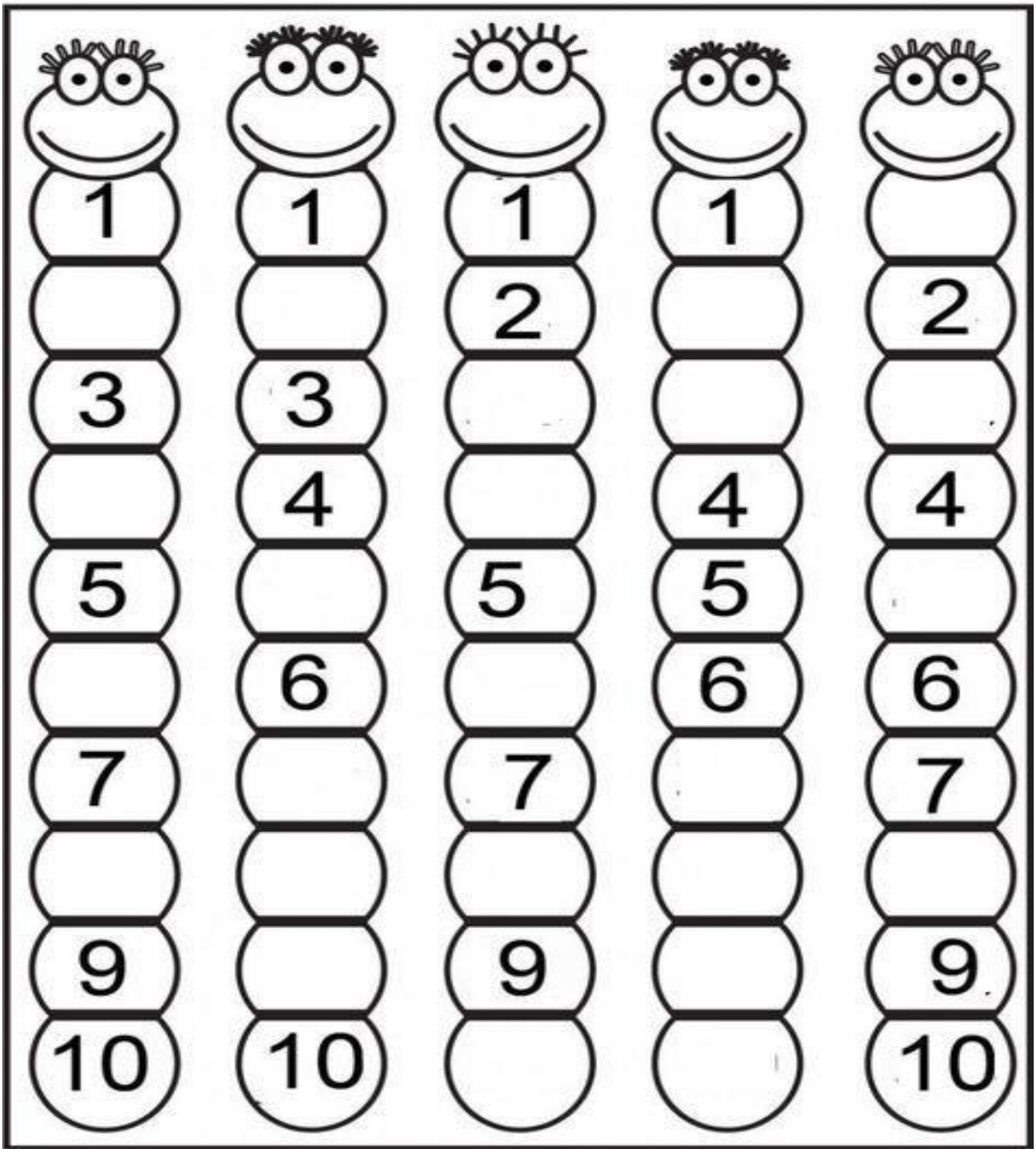

CENTRO EDUCACIONAL ANDRÉ LUIZ

Nome: _____ Data: 30/04/2020

Professora: Hevelin Turma: Pré-Escolar II

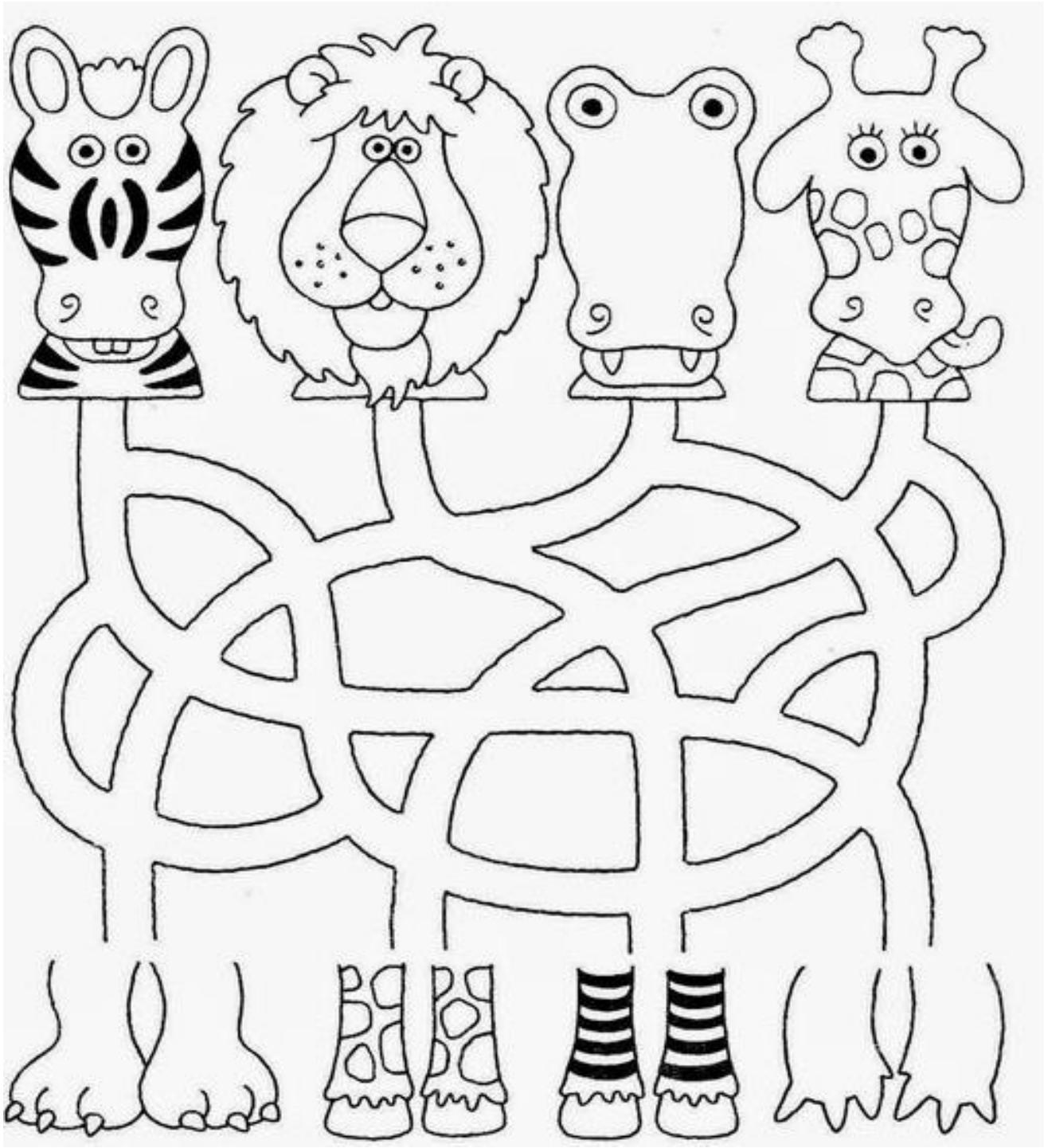